CHALLENGE 11

Perimeter

Write the perimeter of each of these figures. For #2, assume the top edges of the top two blocks in the figure line up exactly.

1.

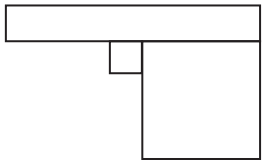

_____

2.

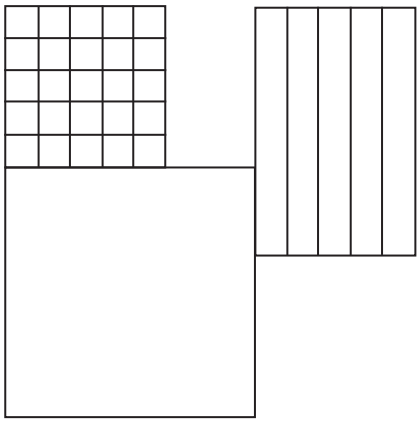

_____

3.

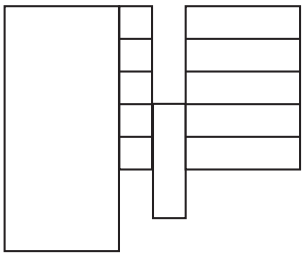

_____

Use an *xy*-block and a 5-block to make shapes with these perimeters. Sketch the shape in each case.

4. $2x + 2y + 2$
5. $2x + 2y + 10$
6. $2y + 12$

7. Repeat problems 4–6, using a *y*-block and a 5*x*-block.
8. Use another combination of blocks to get a perimeter of $2x + 2y + 2$.
9. Use another combination of blocks to get a perimeter of $2x + 2y + 10$.
10. Use another combination of blocks to get a perimeter of $2y + 12$.

© Didax, Inc.