Equivalent Polynomials

Set up the blocks as shown in the figure, simplify, and name the corresponding polynomial.

1.

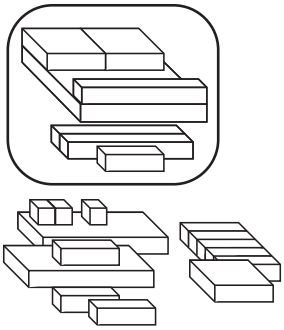

_____ = _____

2.

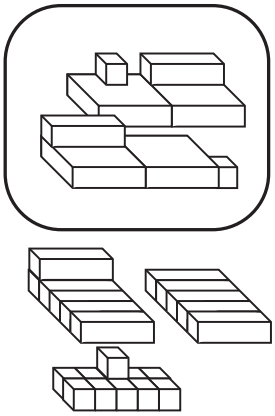

_____ = _____

3.

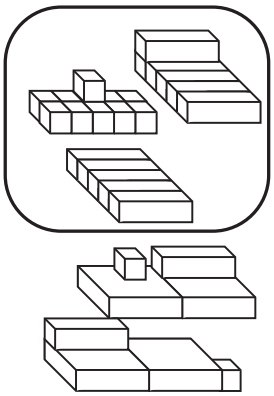

_____ = _____

 © Didax, Inc.